Homework 26/01/24 – Spring 1 Week 3

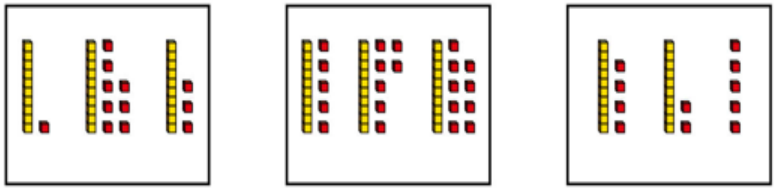

Match the labels to the pictures.

15, 17, 19	11, 18, 13	14, 12, 5

Addition

16 + 3 =

11 + 8 =

15 + 6 =

10 + 4 =

20 + 5 =

I am thinking of a number...

It is **greater** than 5.

It is **less** than 10.

What could my number be?

Can you write your own question for me on the back?

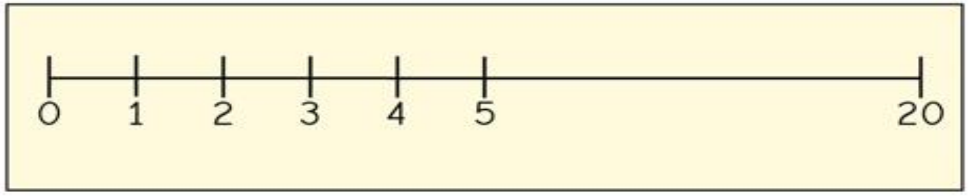

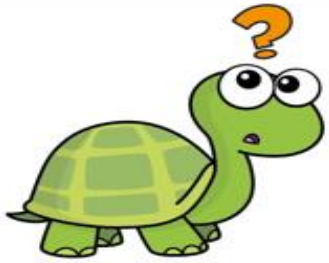

Tiny is trying to draw a number line from 0 to 20

What is wrong with Tiny's number line?
How would you draw the number line?