Homework Summer 1 Week 5 17/05/24

Addition

15 + 8 =

23 + 5 =

12 + 9 =

13 + 10 =

14 + 9 =

18 + 5 =

What is this number?

How many tens?

How many ones?

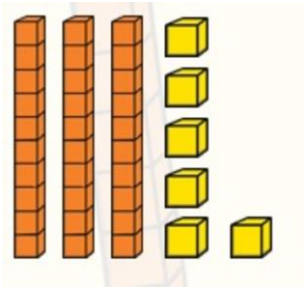

Use >, < or = to complete.

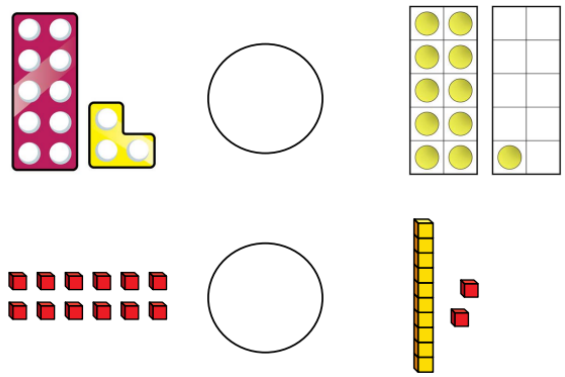

Tick the time that matches each clock.

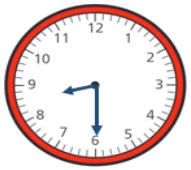

half past 4

half past 8

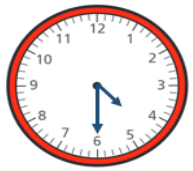

half past four

half past eight

Draw the times on the clock.

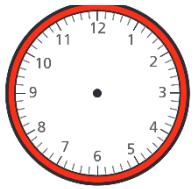

3 o'clock

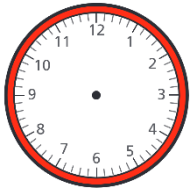

Half past 9

What number is the arrow pointing to? _____

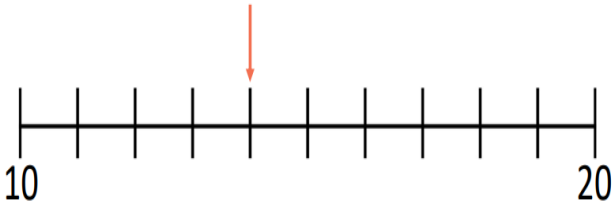

Draw an arrow to show number 19

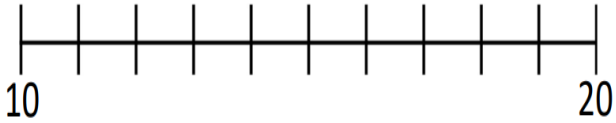

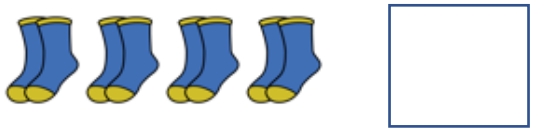

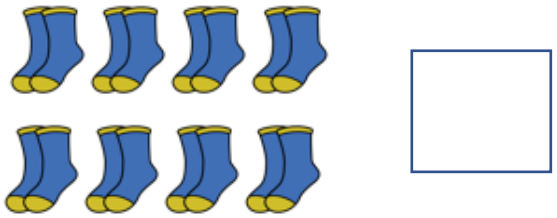

How many socks are there?