Year 5 Homework A – 15th March 2024

Remember to also have a go at TTRS, Spelling Shed and Lexia (if you have it)! All links are on the class page.

Forgotten your login? Let me know!

Shape

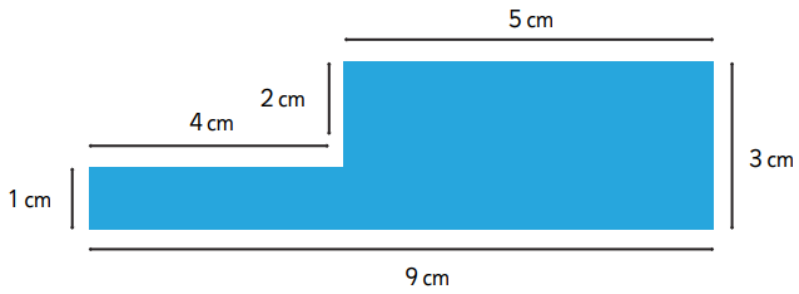

What is the perimeter of this shape?

Reasoning

A school football pitch is 188 metres by 73 metres. Work out the area of the playground.

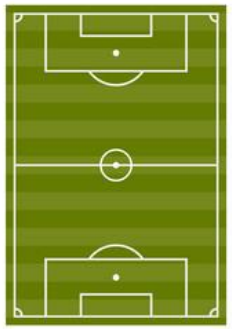

Remember:

1. Multiply by the ones
2. Add a place holder zero
3. Multiply by the tens
4. Add your answers together

Money

Complete the statements:

£3.45	Is more than	£3.20
£4.55	is £1.20 less than	£
£	is £3.55 more than	£1.25

Multiplication

Remember:

1. Multiply by the ones
2. Add a place holder zero
3. Multiply by the tens
4. Add your answers together

a)

		6	4	5
x			5	5

b)

		4	2	8
x			4	3

Multiplication

2 x 5 = _____.

9 x 3 = _____.

12 x 8 = _____.

11 x 4 = _____.

6 x 6 = _____.

7 x 1 = _____.

10 x 12 = _____.

4 x 9 = _____.

90 ÷ 9 = _____.

21 ÷ 7 = _____.

77 ÷ 77 = _____.

254 ÷ 1 = _____.