Greater than or Less than

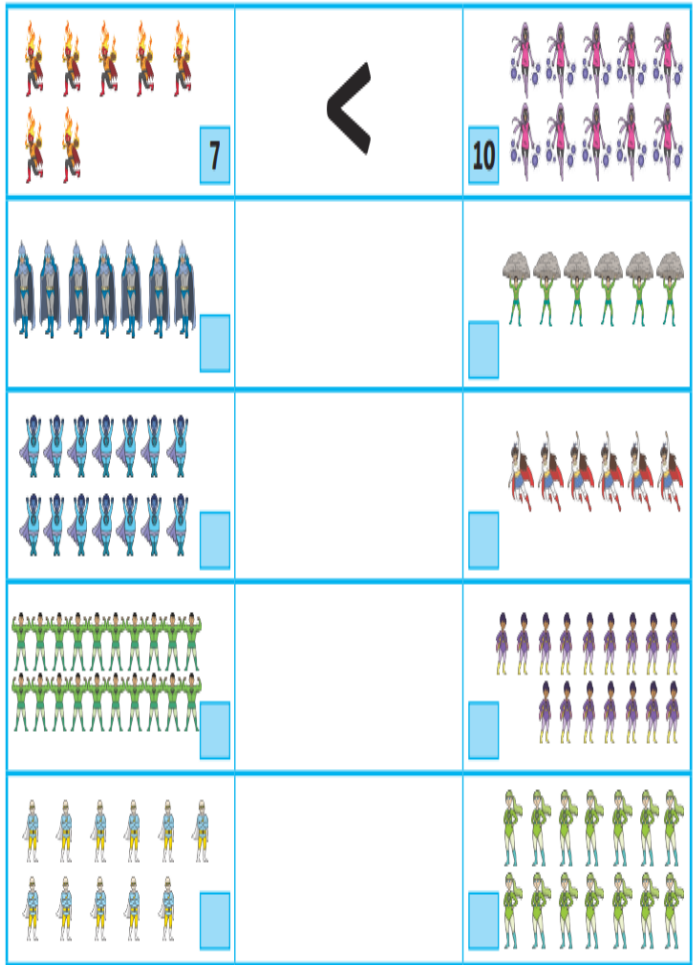

Can you find the missing part and write the number sentence for each?

8 - 3 = ☐

5 - 1 = ☐

☐ – ☐ = ☐

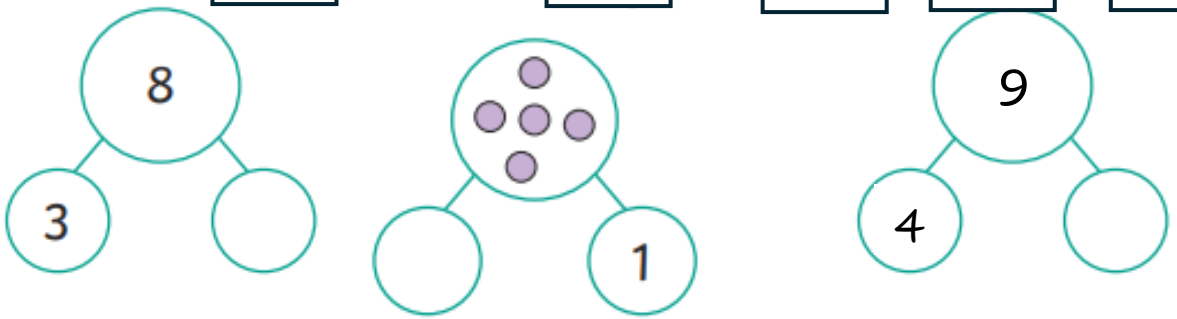

1 less than 14 is → ☐

1 less than 15 is → ☐

1 less than 17 is → ☐

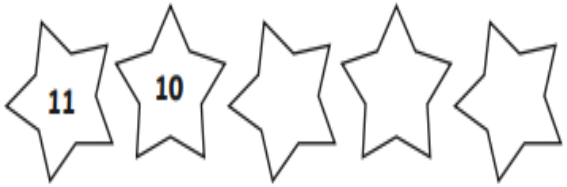

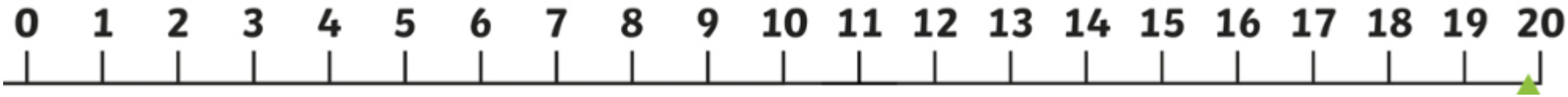

Count back. Fill in the missing numbers.